All In The Fact Family

1st GRADE

8	+	6	=	14
6	+	8	=	14
14	-	8	=	___
___	-	___	=	___

3 + 7 = 10

7 + 3 = 10

☐ - 3 = 7

10 - 7 = 3

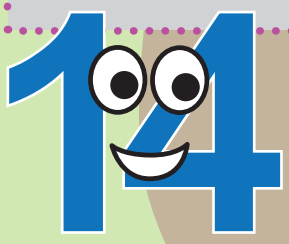

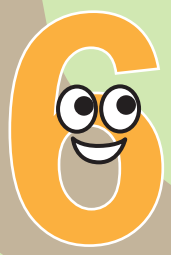

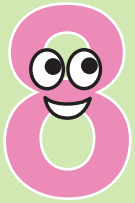

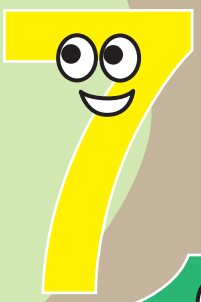

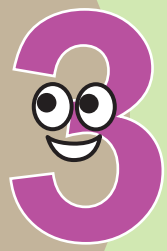

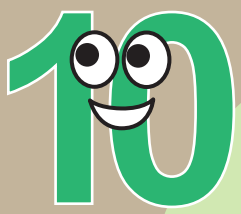

education.com

Table of Contents

All in the Fact Family

Addition and Subtraction Connections 1
Addition and Subtraction Connections 2
Inverse Addition Practice
Inverse Subtraction Practice
Addition and Subtraction Challenge
Fact Family Houses
Fact Families
Icy Fact Families
Snail Fact Families
Reach for the Stars #1
Reach for the Stars #2
Reach for the Stars #3
Checking Subtraction
Fact Family Dice
Fact Family Dice #2
Fact Family Mix Up #1
Fact Family Mix Up #2
Fact Family Mix Up #3
Domino Fact Families #1
Domino Fact Families #2
Domino Fact Families #3
Making Number Connections
Hunting for Fact Families: Numbers 1-15
Hunting for Fact Families: Numbers 10-25
Hunting for Fact Families: Numbers 25-50
Where's the Fact Family? 1
Where's the Fact Family? 2
Where's the Fact Family? 3

Certificate of Completion

Want more workbooks? Join Education.com Plus to save time and money.
http://www.education.com/education-plus/

Copyright © 2014 Education.com. All Rights Reserved

ADDITION AND SUBTRACTION CONNECTIONS 1

In math, we say that subtraction is the ***inverse*** of addition. That means that they are opposites... they ***undo*** each other. You can subtract to double check an addition problem.

EXAMPLE: If you know that 3 + 7 = 10... then you can subtract using those same numbers to check your thinking: 10 - 7 = 3 or 10 - 3 = 7!

DIRECTIONS: Find the missing number in the first column and complete the addition number sentence. Then subtract to double check your thinking. Write a subtraction number sentence in the blank box to show the ***inverse*** of what you added.

If 6 + 4 = 10	then 10 - 4 = 6 *(or 10 - 6 = 4)
If 8 + _____ = 10	then
If 12 + _____ = 17	then
If 3 + _____ = 12	then
If 9 + _____ = 13	then
If 7 + _____ = 9	then
If 8 + _____ = 11	then
If 2 + _____ = 8	then
If 4 + _____ = 16	then
If 5 + _____ = 14	then

* Children do not have to write both subtraction options in their answer.

education.com

Copyright © 2014 Education.com LLC All Rights Reserved
More worksheets at www.education.com/worksheets

ADDITION AND SUBTRACTION CONNECTIONS 2

In math, we say that addition is the ***inverse*** of subtraction. That means that they are opposites... they ***undo*** each other. You can add to double check any subtraction problem.

EXAMPLE: If you know that 8 - 6 = 2... then you can add using those same numbers to check your thinking: 2 + 6 = 8 or 6 + 2 = 8!

DIRECTIONS: Find the missing number in the first column and complete the subtraction number sentence. Then add to double check your thinking. Write an addition number sentence in the blank box to show the ***inverse*** of what you subtracted.

If 10 - 4 = 6	then 4 + 6 = 10 *(or 6 + 4 = 10)
If 8 - _____ = 3	then
If 15 - _____ = 10	then
If 11 - _____ = 4	then
If 9 - _____ = 2	then
If 12 - _____ = 8	then
If 17 - _____ = 11	then
If 13 - _____ = 7	then
If 24 - _____ = 14	then
If 14 - _____ = 9	then

* Children do not have to write both subtraction options in their answer.

education.com

Copyright © 2014 Education.com LLC All Rights Reserved
More worksheets at www.education.com/worksheets

INVERSE ADDITION PRACTICE

The missing number in these addition problems all come at the beginning of the number sentences. Can you work backwards using the ***inverse operation*** (subtraction) to complete each problem? Give it a try!

1. _____ + 3 = 6
2. _____ + 8 = 11
3. _____ + 1 = 3
4. _____ + 10 = 17
5. _____ + 5 = 8
6. _____ + 10 = 12
7. _____ + 4 = 8
8. _____ + 9 = 15
9. _____ + 2 = 10
10. _____ + 14 = 18
11. _____ + 11 = 13
12. _____ + 3 = 5
13. _____ + 12 = 16
14. _____ + 2 = 7
15. _____ + 13 = 14
16. _____ + 5 = 9
17. _____ + 6 = 19
18. _____ + 7 = 20

education.com

Copyright © 2014 Education.com LLC All Rights Reserved
More worksheets at www.education.com/worksheets

INVERSE SUBTRACTION PRACTICE

The missing number in these subtraction problems all come at the beginning of the number sentences. Can you work backwards using the ***inverse operation*** (addition) to complete each problem? Give it a try!

1. _____ - 9 = 8
2. _____ - 4 = 14
3. _____ - 6 = 11
4. _____ - 1 = 17
5. _____ - 10 = 2
6. _____ - 4 = 12
7. _____ - 2 = 16
8. _____ - 12 = 5
9. _____ - 8 = 9
10. _____ - 16 = 3
11. _____ - 3 = 6
12. _____ - 7 = 10
13. _____ - 3 = 15
14. _____ - 11 = 4
15. _____ - 2 = 18
16. _____ - 5 = 7
17. _____ - 1 = 19
18. _____ - 5 = 13

education.com

Copyright © 2014 Education.com LLC All Rights Reserved
More worksheets at www.education.com/worksheets

ADDITION AND SUBTRACTION CHALLENGE:

INVERSE OPERATIONS!

Look carefully at these addition and subtraction problems. Fill in what is missing to complete the inverse operation. Can you follow the pattern?

1	20 + 7 = 27	so then	27 - 7 = 20
2	18 + 5 = 23	so then	23 - 5 = ☐
3	39 + 8 = ☐	so then	47 - 8 = ☐
4	56 + ☐ = 60	so then	60 - ☐ = 56
5	66 + 10 = ☐	so then	☐ - 10 = 66
6	100 + ☐ = 150	so then	150 - ☐ = 100
7	200 + 100 = ☐	so then	300 - 200 = ☐
8	125 + ☐ = 140	so then	140 - ☐ = 125
9	92 + 11 = ☐	so then	☐ - 11 = 92

education.com

Copyright © 2014 Education.com LLC All Rights Reserved
More worksheets at www.education.com/worksheets

FACT FAMILY HOUSES

Each triangle contains the numbers in a ***fact family***. Add or subtract using the three numbers.

10
2 8

___ + ___ = ___
___ + ___ = ___
___ - ___ = ___
___ - ___ = ___

14
8 6

___ + ___ = ___
___ + ___ = ___
___ - ___ = ___
___ - ___ = ___

13
9 4

___ + ___ = ___
___ + ___ = ___
___ - ___ = ___
___ - ___ = ___

17
11 6

___ + ___ = ___
___ + ___ = ___
___ - ___ = ___
___ - ___ = ___

16
7 9

___ + ___ = ___
___ + ___ = ___
___ - ___ = ___
___ - ___ = ___

11
6 5

___ + ___ = ___
___ + ___ = ___
___ - ___ = ___
___ - ___ = ___

14
5 9

___ + ___ = ___
___ + ___ = ___
___ - ___ = ___
___ - ___ = ___

20
5 15

___ + ___ = ___
___ + ___ = ___
___ - ___ = ___
___ - ___ = ___

12
4 8

___ + ___ = ___
___ + ___ = ___
___ - ___ = ___
___ - ___ = ___

education.com

Copyright © 2014 Education.com LLC All Rights Reserved
More worksheets at www.education.com/worksheets

FACT FAMILIES

Each rectangle contains the numbers in a ***fact family***. Add or subtract using the three numbers.

9
4 5

____ + ____ = ____
____ + ____ = ____
____ - ____ = ____
____ - ____ = ____

13
7 6

____ + ____ = ____
____ + ____ = ____
____ - ____ = ____
____ - ____ = ____

10
6 4

____ + ____ = ____
____ + ____ = ____
____ - ____ = ____
____ - ____ = ____

12
5 7

____ + ____ = ____
____ + ____ = ____
____ - ____ = ____
____ - ____ = ____

17
8 9

____ + ____ = ____
____ + ____ = ____
____ - ____ = ____
____ - ____ = ____

15
8 7

____ + ____ = ____
____ + ____ = ____
____ - ____ = ____
____ - ____ = ____

16
10 6

____ + ____ = ____
____ + ____ = ____
____ - ____ = ____
____ - ____ = ____

8
2 6

____ + ____ = ____
____ + ____ = ____
____ - ____ = ____
____ - ____ = ____

10
3 7

____ + ____ = ____
____ + ____ = ____
____ - ____ = ____
____ - ____ = ____

education.com

Copyright © 2014 Education.com LLC All Rights Reserved
More worksheets at www.education.com/worksheets

ICY FACT FAMILIES

Fill in the missing numbers in the addition and subtraction problems. Then finish the fact families by writing the missing numbers.

1 + 9 = _____

9 + 1 = _____

1 9

10 - 1 = _____

10 - _____ = 1

6 + 2 = _____

2 + _____ = 8

8

6

8 - 6 = _____

8 - _____ = 6

education.com

Copyright © 2014 Education.com LLC All Rights Reserved
More worksheets at www.education.com/worksheets

PAGE 2

4 + 3 = _____

3 + _____ = 7

3 4

7 - 4 = _____

7 - _____ = 4

3 + 2 = _____

2 + _____ = 5

5

3

5 - 3 = _____

5 - _____ = 3

education.com

Copyright © 2014 Education.com LLC All Rights Reserved
More worksheets at www.education.com/worksheets

SNAIL FACT FAMILIES

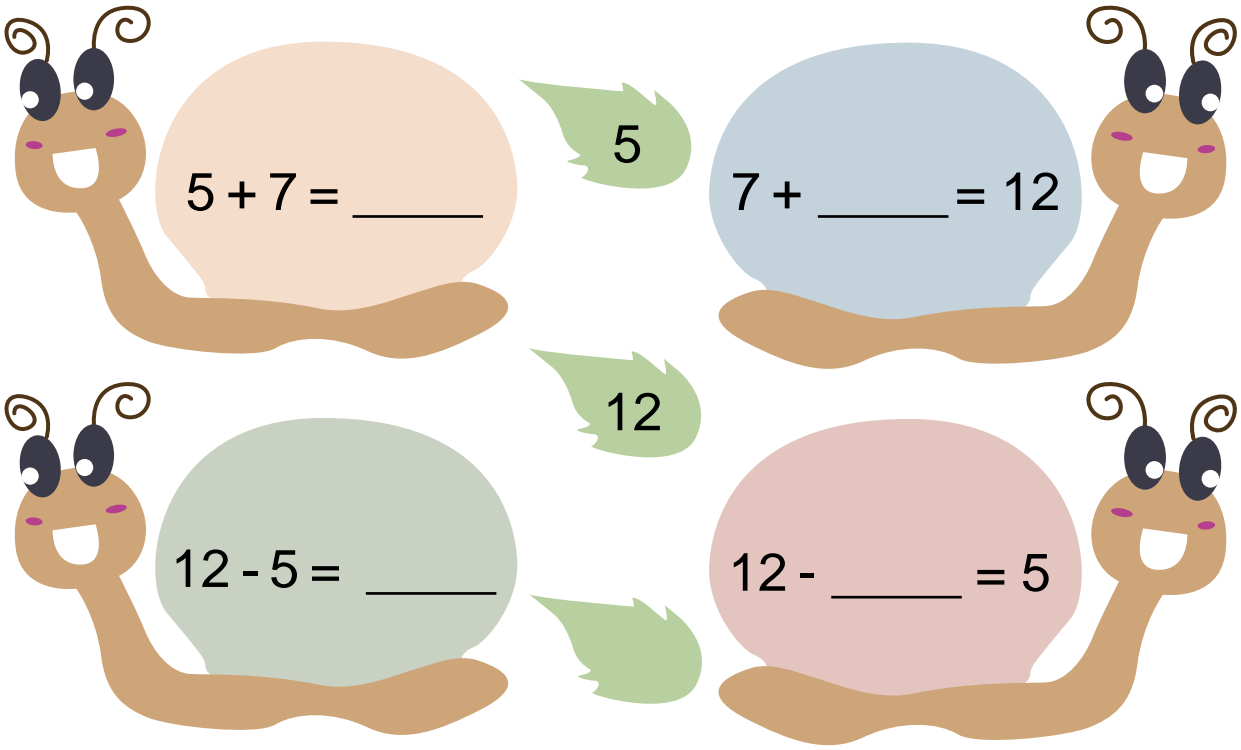

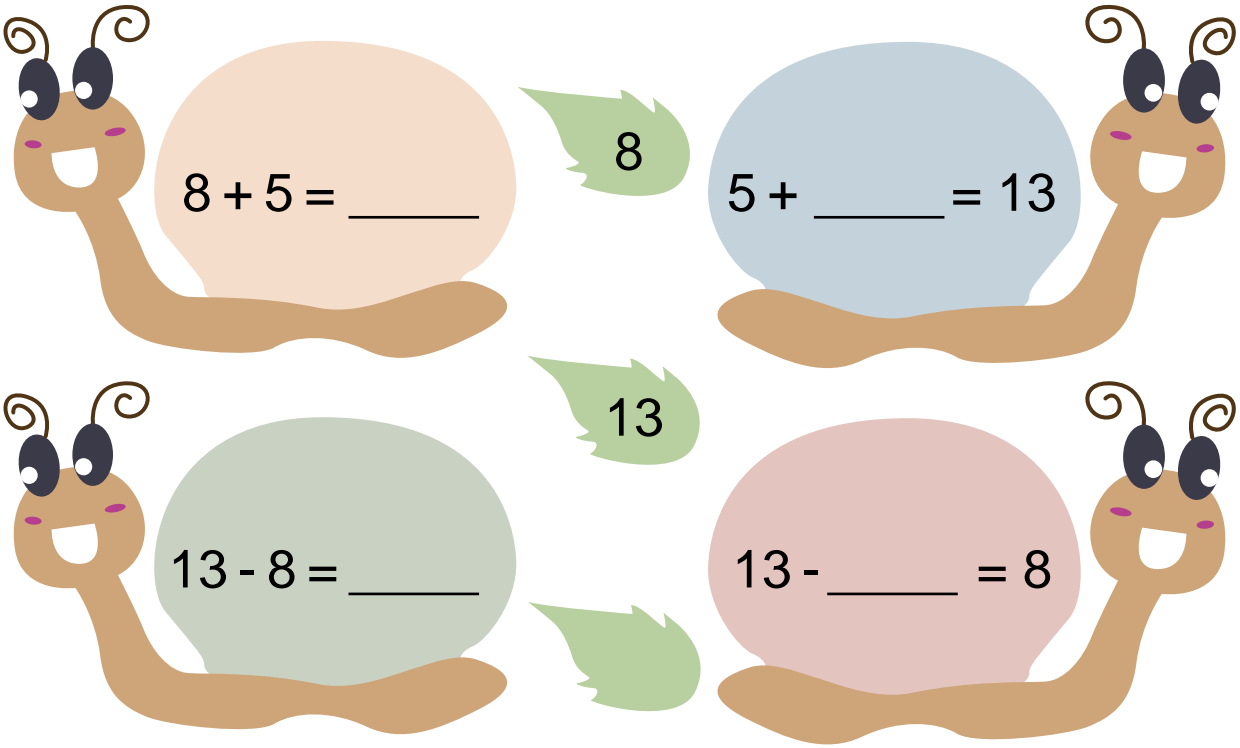

Finish the fact families by writing the missing numbers. Then write the missing third number on the blank leaf.

education.com

Copyright © 2014 Education.com LLC All Rights Reserved
More worksheets at www.education.com/worksheets

PAGE 2

9 + 5 = _____

9

5 + _____ = 14

14

14 - 9 = _____

14 - _____ = 9

7 + 8 = _____

7

8 + _____ = 15

15

15 - 7 = _____

15 - _____ = 7

education.com

Copyright © 2014 Education.com LLC All Rights Reserved
More worksheets at www.education.com/worksheets

REACH FOR THE STARS

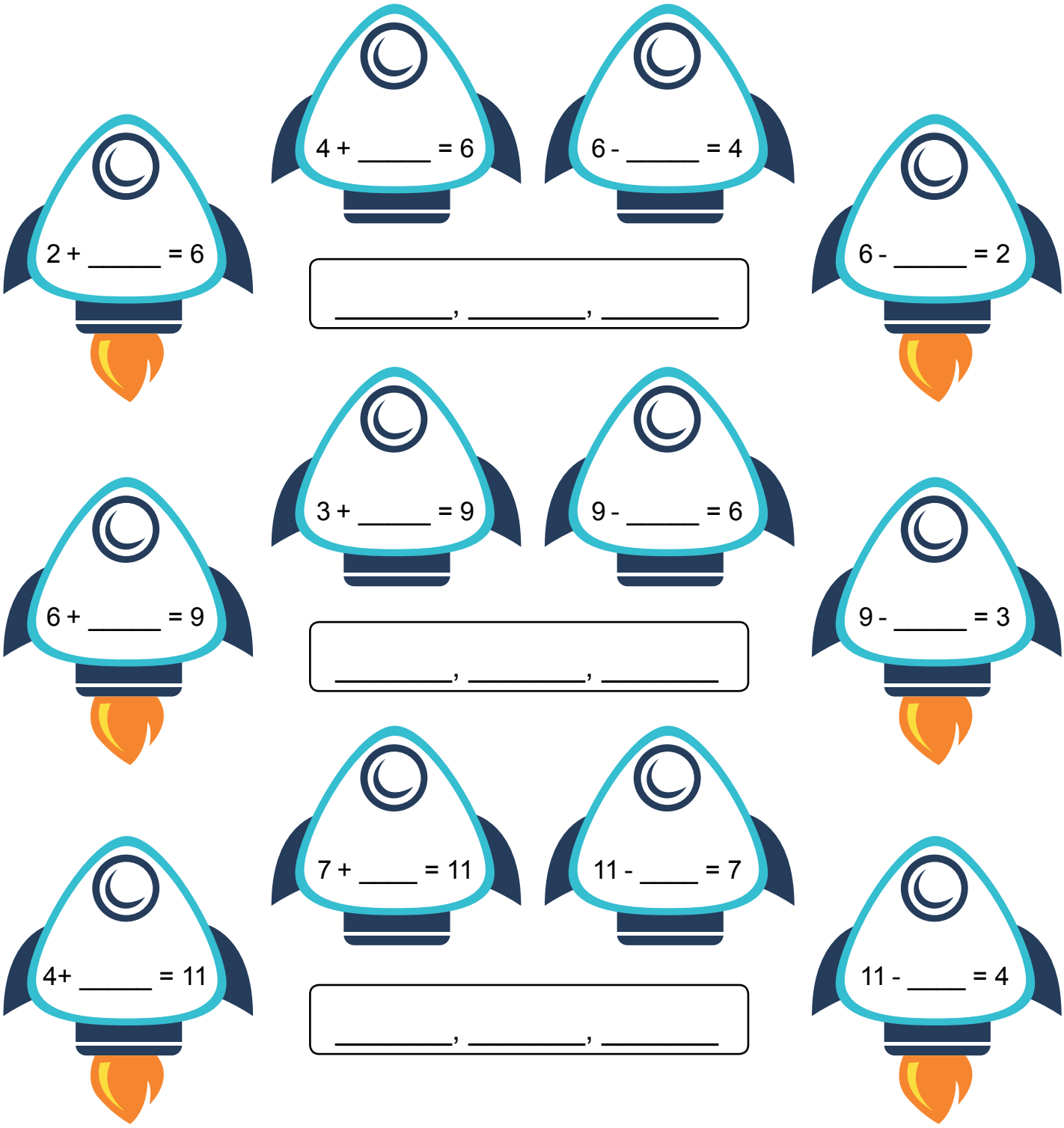

PILOTS, PREPARE FOR TAKEOFF!

Fill in the blank to complete the math problem on each spaceship below. Then write the three numbers you used for this fact family in the empty box.

education.com

Copyright © 2014 Education.com LLC All Rights Reserved
More worksheets at www.education.com/worksheets

REACH FOR THE STARS

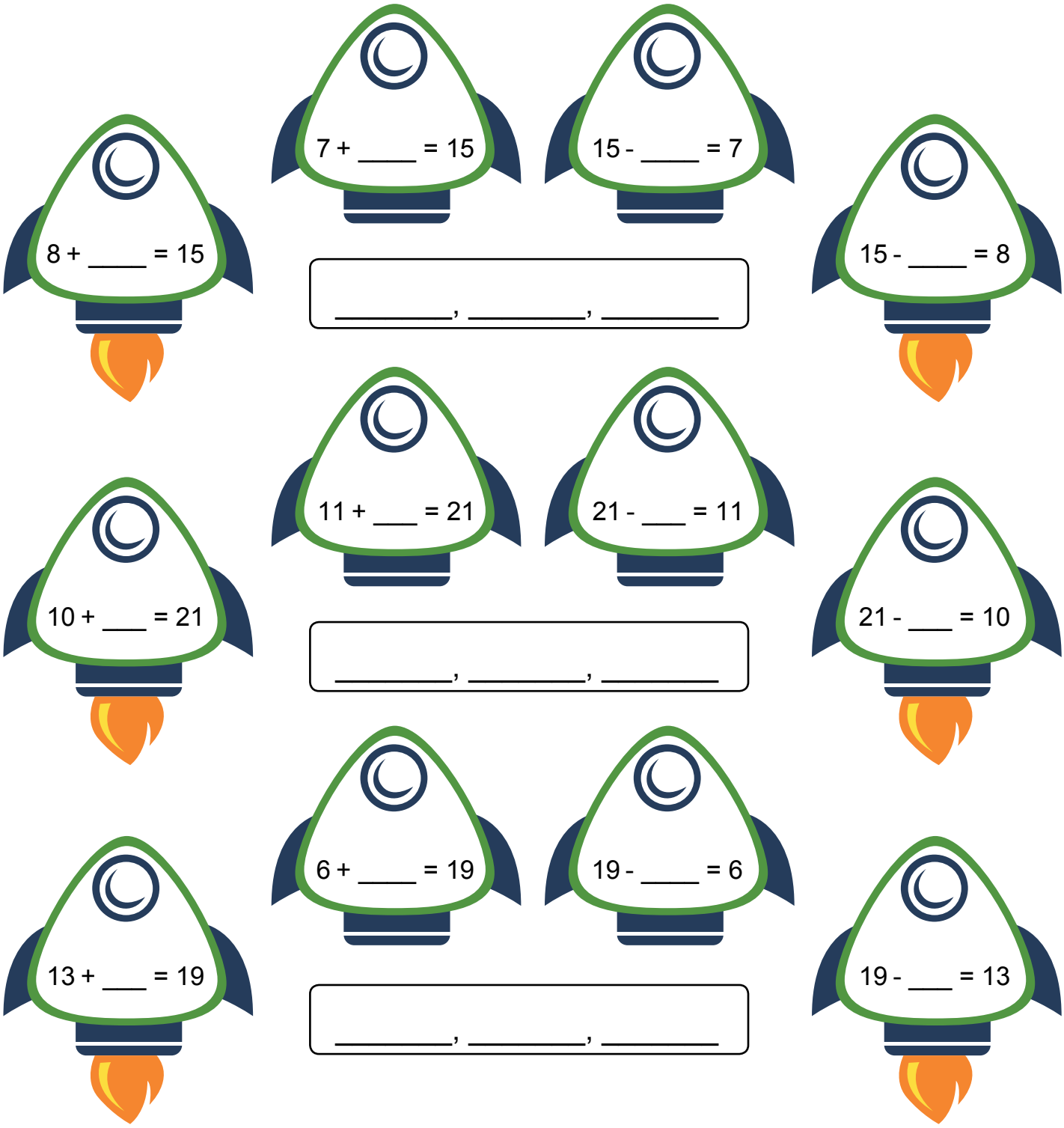

PILOTS, PREPARE FOR TAKEOFF!

Fill in the blank to complete the math problem on each spaceship below. Then write the three numbers you used for this fact family in the empty box.

education.com

Copyright © 2014 Education.com LLC All Rights Reserved
More worksheets at www.education.com/worksheets

REACH FOR THE STARS

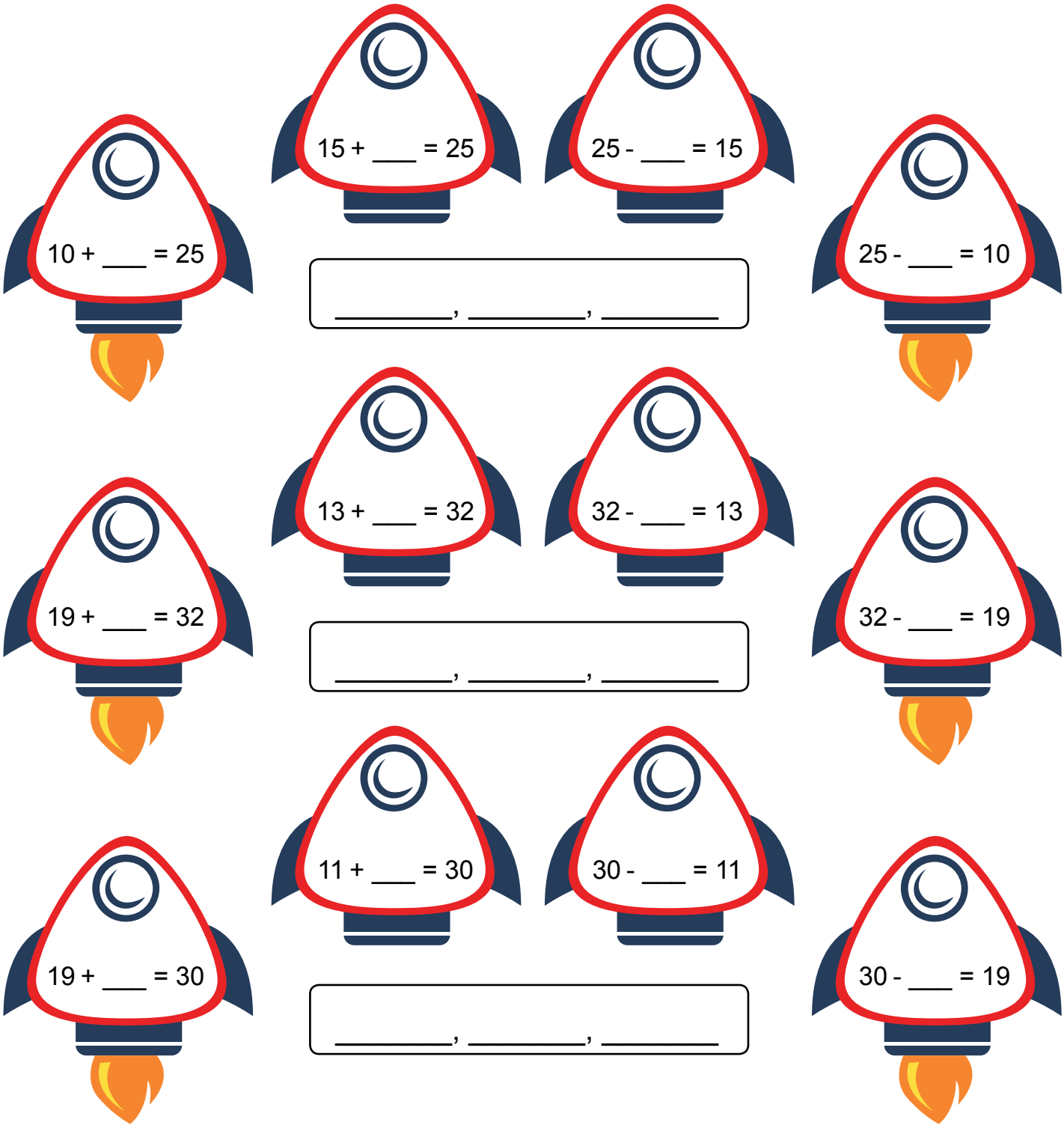

PILOTS, PREPARE FOR TAKEOFF!

Fill in the blank to complete the math problem on each spaceship below. Then write the three numbers you used for this fact family in the empty box.

education.com

Copyright © 2014 Education.com LLC All Rights Reserved
More worksheets at www.education.com/worksheets

CHECKING SUBTRACTION

Subtract, then add to check your answer.

EXAMPLE: 14 - 9 = **5** and **5** + 9 = 14

Now complete the fact family with the numbers used above.

14 - **5** = **9** and **9** + **5** = **14**

1

13 - 9 = _____ and _____ + 9 = 13

☐ - ☐ = ☐ and ☐ + ☐ = ☐

2

12 - 5 = _____ and _____ + 5 = 12

☐ - ☐ = ☐ and ☐ + ☐ = ☐

3

16 - 7 = _____ and _____ + 7 = 16

☐ - ☐ = ☐ and ☐ + ☐ = ☐

education.com

Copyright © 2014 Education.com LLC All Rights Reserved
More worksheets at www.education.com/worksheets

4

11 - 3 = _____ and _____ + 3 = 11

☐ - ☐ = ☐ and ☐ + ☐ = ☐

5

14 - 8 = _____ and _____ + 8 = 14

☐ - ☐ = ☐ and ☐ + ☐ = ☐

6

18 - 8 = _____ and _____ + 8 = 18

☐ - ☐ = ☐ and ☐ + ☐ = ☐

7

13 - 4 = _____ and _____ + 4 = 13

☐ - ☐ = ☐ and ☐ + ☐ = ☐

education.com

Copyright © 2014 Education.com LLC All Rights Reserved
More worksheets at www.education.com/worksheets

8

19 - 1 = _____ and _____ + 1 = 19

☐ - ☐ = ☐ and ☐ + ☐ = ☐

9

10 - 4 = _____ and _____ + 4 = 10

☐ - ☐ = ☐ and ☐ + ☐ = ☐

10

13 - 9 = _____ and _____ + 9 = 13

☐ - ☐ = ☐ and ☐ + ☐ = ☐

11

15 - 3 = _____ and _____ + 3 = 15

☐ - ☐ = ☐ and ☐ + ☐ = ☐

education.com

Copyright © 2014 Education.com LLC All Rights Reserved
More worksheets at www.education.com/worksheets

FACT FAMILY DICE

Add together the two dice to find the missing fact family number. Fill in the fact triangle using these numbers. Remember that the biggest number always sits at the top of the triangle! Then build your fact family number sentences using the blank lines.

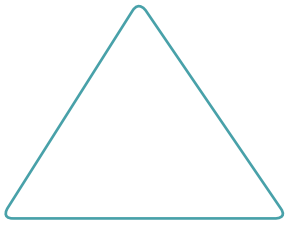

_____ + _____ = _____

_____ + _____ = _____

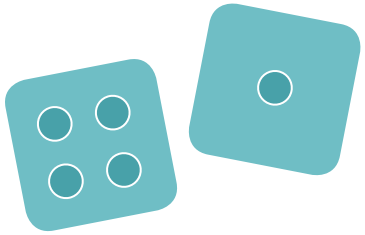

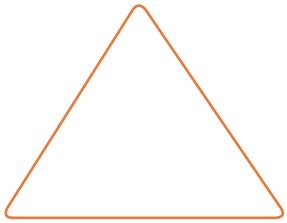

_____ + _____ = _____

_____ + _____ = _____

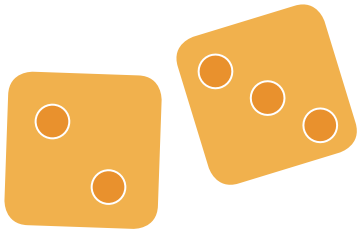

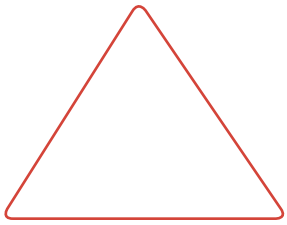

_____ + _____ = _____

_____ + _____ = _____

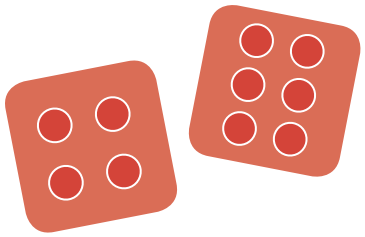

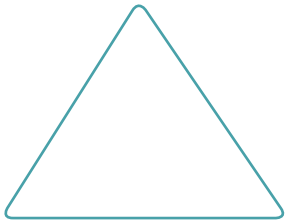

_____ + _____ = _____

_____ + _____ = _____

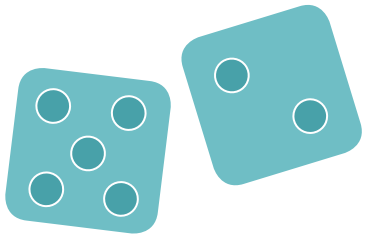

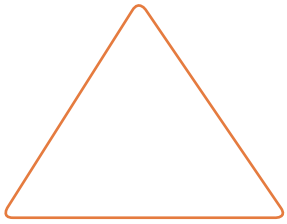

_____ + _____ = _____

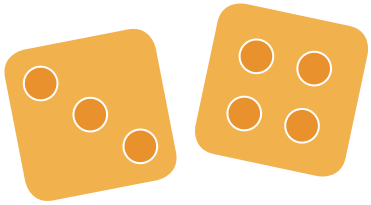

_____ + _____ = _____

education.com

Copyright © 2014 Education.com LLC All Rights Reserved
More worksheets at www.education.com/worksheets

FACT FAMILY DICE # 2

Now ***subtract*** the two dice to find the missing fact family number. Fill in the fact triangle using these numbers. Remember that the biggest number always sits at the top of the triangle! Then build your fact family number sentences using the blank lines.

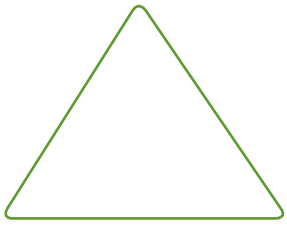

_____ - _____ = _____

_____ - _____ = _____

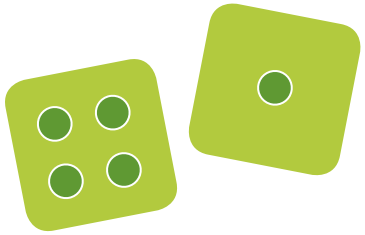

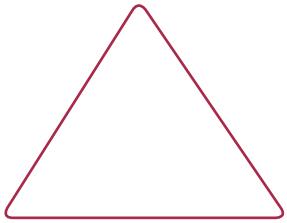

_____ - _____ = _____

_____ - _____ = _____

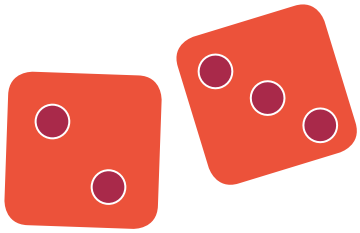

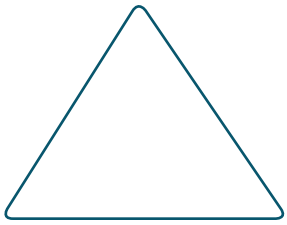

_____ - _____ = _____

_____ - _____ = _____

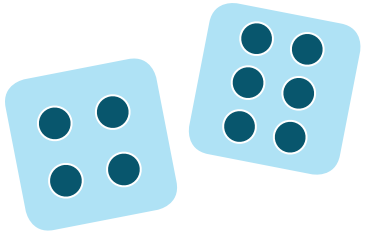

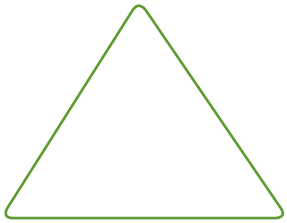

_____ - _____ = _____

_____ - _____ = _____

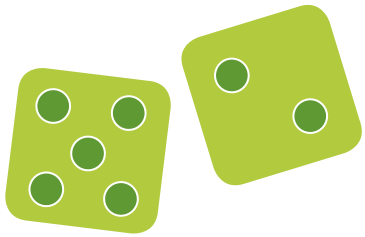

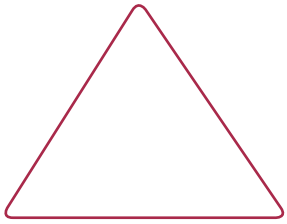

_____ - _____ = _____

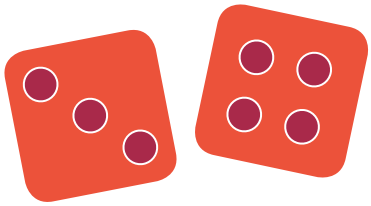

_____ - _____ = _____

education.com

Copyright © 2014 Education.com LLC All Rights Reserved
More worksheets at www.education.com/worksheets

FACT FAMILY MIX UP!

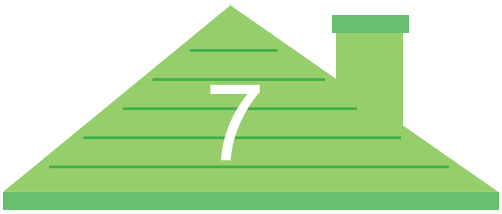

Fill in the missing numbers in the fact family house. Then, find the roof that matches the bottom of the house and draw a line to connect the two pieces.

3 + ☐ = 10
7 + 3 = 10

☐ - 3 = 7
10 - 7 = 3

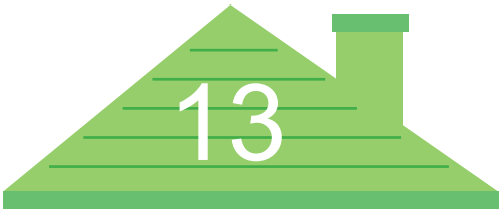

☐ + 8 = 9
8 + 1 = 9

9 - 1 = 8
9 - 8 = ☐

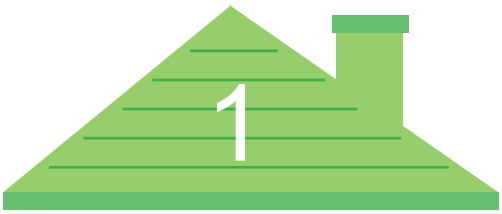

2 + ☐ = 13
11 + 2 = 13

☐ - 2 = 11
13 - 11 = ☐

education.com

Copyright © 2014 Education.com LLC All Rights Reserved
More worksheets at www.education.com/worksheets

FACT FAMILY MIX UP!

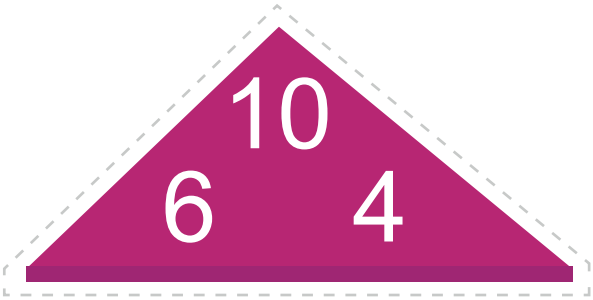

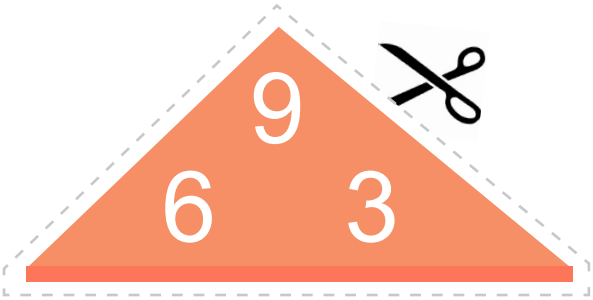

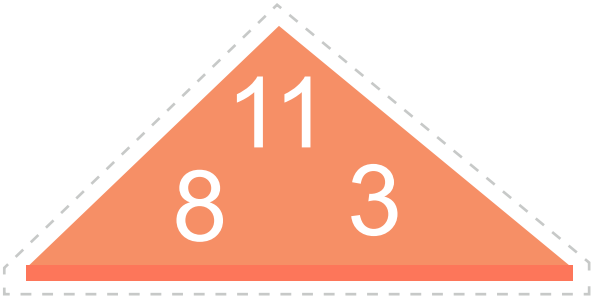

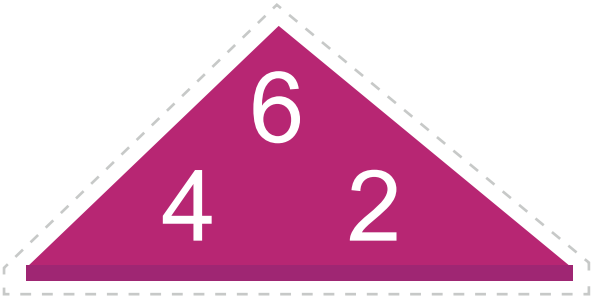

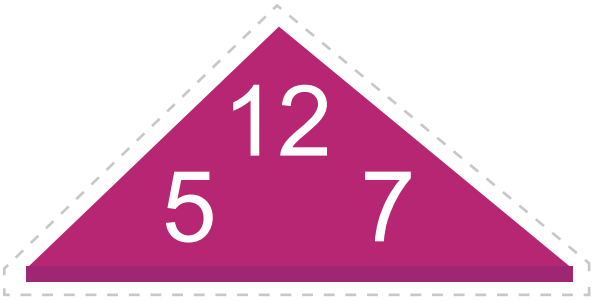

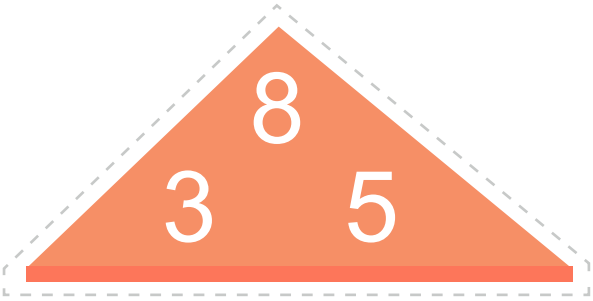

Cut out all of the roof pieces on page 1. Find the bottom of the house on page 2 that matches each roof and glue your house pieces together. If a fact family house is missing some information, make sure to fill it in yourself.

education.com

Copyright © 2014 Education.com LLC All Rights Reserved
More worksheets at www.education.com/worksheets

6 + 4 = ☐ 4 + 6 = ☐

10 - 6 = 4 10 - 4 = ☐

5 + ☐ = 8 3 + 5 = 8

☐ - 5 = 3 8 - 3 = ☐

☐ + 3 = 11 3 + 8 = ☐

11 - 8 = 3 11 - 3 = 8

6 + 3 = ☐ 3 + 6 = ☐

9 - 6 = 3 9 - 3 = ☐

2 + ☐ = 6 4 + 2 = 6

☐ - 2 = 4 6 - 4 = ☐

☐ + 7 = 12 7 + 5 = ☐

12 - 5 = 7 12 - 7 = 5

education.com

Copyright © 2014 Education.com LLC All Rights Reserved
More worksheets at www.education.com/worksheets

FACT FAMILY MIX UP!

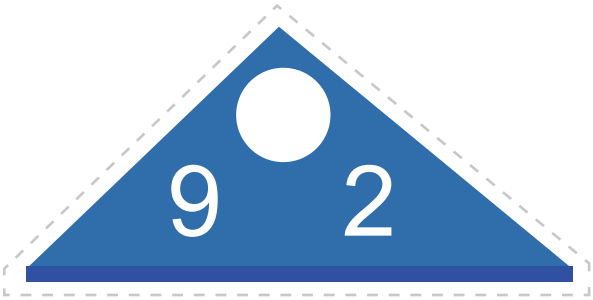

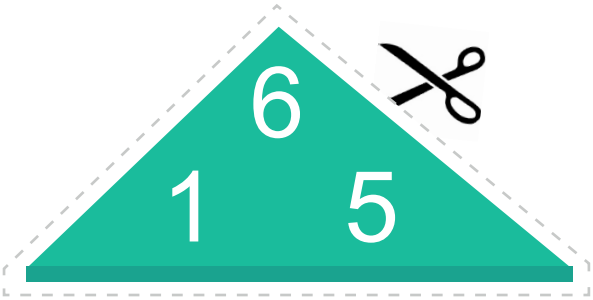

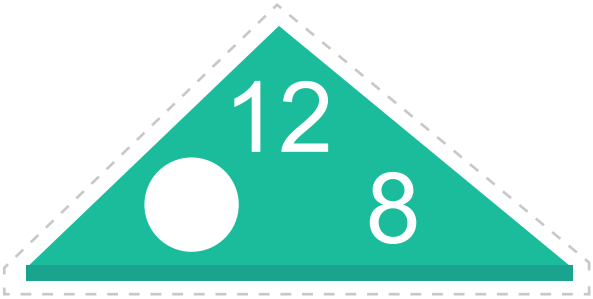

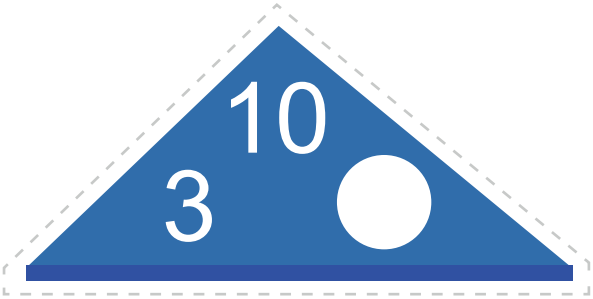

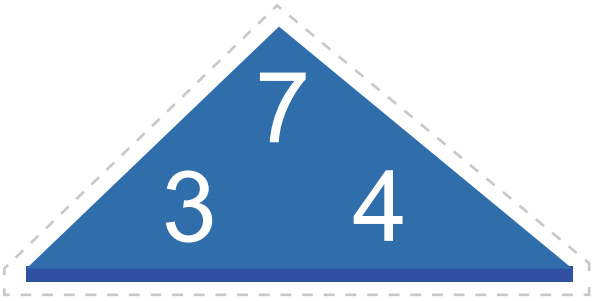

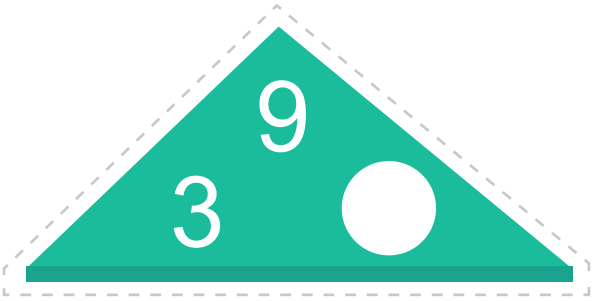

Cut out all of the roof pieces on page 1. Find the bottom of the house on page 2 that matches each roof and glue your house pieces together. If a fact family house is missing some information, make sure to fill it in yourself!

education.com

Copyright © 2014 Education.com LLC All Rights Reserved
More worksheets at www.education.com/worksheets

5 + ☐ = 6 1 + 5 = 6

☐ - 5 = 1 6 - 1 = ☐

3 + ☐ = 10 7 + 3 = 10

10 - 3 = ☐ 10 - 7 = ☐

4 + 3 = 7 4 + 3 = ☐

☐ - 4 = 3 ☐ - 3 = 4

8 + 4 = ☐ 4 + 8 = ☐

12 - 8 = 4 12 - 4 = 8

6 + ☐ = 9 3 + 6 = 9

☐ - 6 = 3 9 - 6 = ☐

☐ + 9 = 11 9 + 2 = ☐

11 - 2 = 9 11 - 9 = 2

education.com

Copyright © 2014 Education.com LLC All Rights Reserved
More worksheets at www.education.com/worksheets

DOMINO FACT FAMILIES

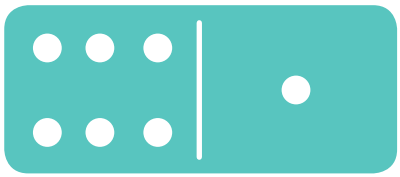

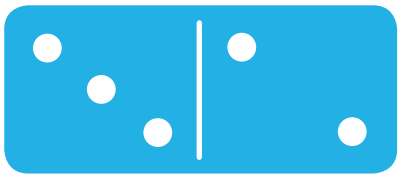

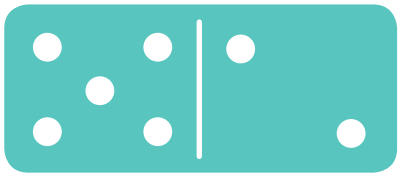

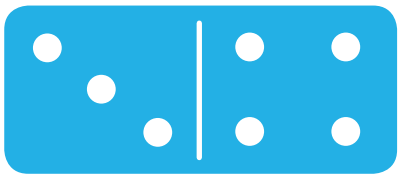

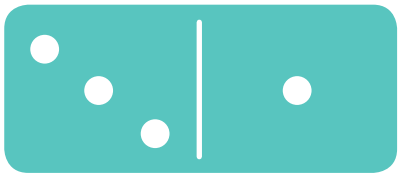

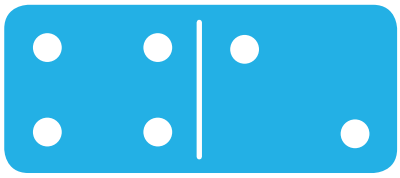

Add the domino dots together to find a total. Then use these three numbers to build your fact family number sentences.

education.com

Copyright © 2014 Education.com LLC All Rights Reserved
More worksheets at www.education.com/worksheets

DOMINO FACT FAMILIES

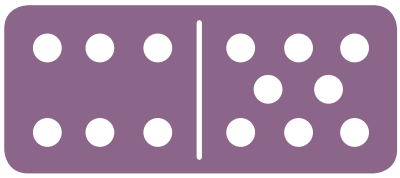

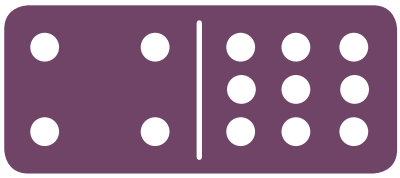

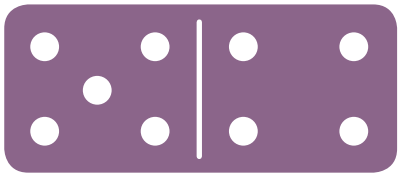

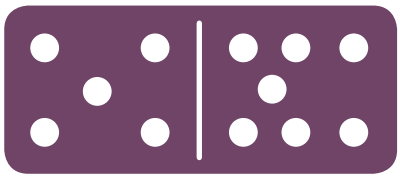

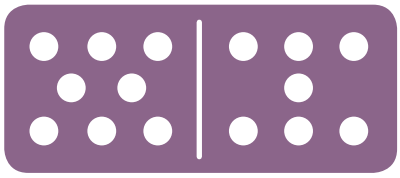

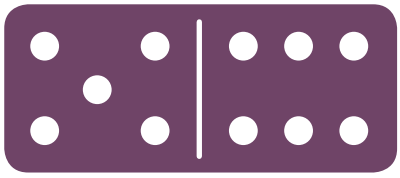

Add the domino dots together to find a total. Then use these three numbers to build your fact family number sentences.

education.com

Copyright © 2014 Education.com LLC All Rights Reserved
More worksheets at www.education.com/worksheets

DOMINO FACT FAMILIES

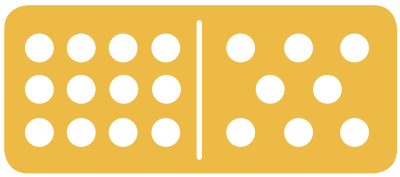

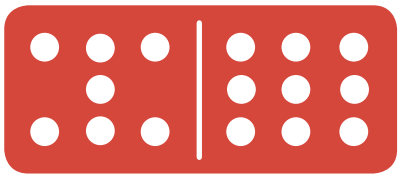

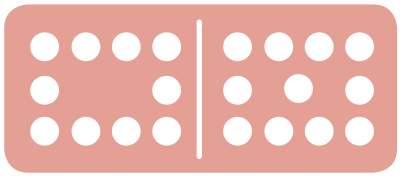

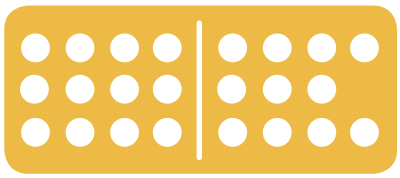

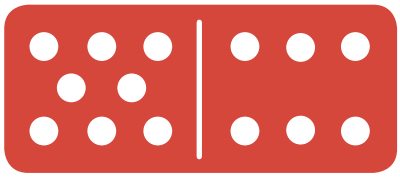

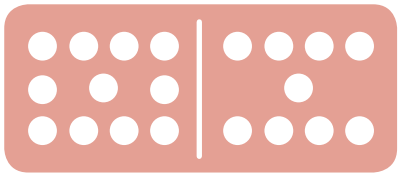

Add the domino dots together to find a total. Then use these three numbers to build your fact family number sentences.

education.com

Copyright © 2014 Education.com LLC All Rights Reserved
More worksheets at www.education.com/worksheets

MAKING NUMBER CONNECTIONS

Complete the fact family houses below. Then use the word bank at the bottom of the page to answer the questions.

10
6 4

___ + ___ = ___ ___ + ___ = ___

___ - ___ = ___ ___ - ___ = ___

16
14 2

___ + ___ = ___ ___ + ___ = ___

___ - ___ = ___ ___ - ___ = ___

8
5 3

___ + ___ = ___ ___ + ___ = ___

___ - ___ = ___ ___ - ___ = ___

16
9 7

___ + ___ = ___ ___ + ___ = ___

___ - ___ = ___ ___ - ___ = ___

15
12 3

___ + ___ = ___ ___ + ___ = ___

___ - ___ = ___ ___ - ___ = ___

21
13 8

___ + ___ = ___ ___ + ___ = ___

___ - ___ = ___ ___ - ___ = ___

education.com

Copyright © 2014 Education.com LLC All Rights Reserved
More worksheets at www.education.com/worksheets

12

4 2

___ + ___ = ___ ___ + ___ = ___

___ - ___ = ___ ___ - ___ = ___

20

19 1

___ + ___ = ___ ___ + ___ = ___

___ - ___ = ___ ___ - ___ = ___

11

6 5

___ + ___ = ___ ___ + ___ = ___

___ - ___ = ___ ___ - ___ = ___

9

7 2

___ + ___ = ___ ___ + ___ = ___

___ - ___ = ___ ___ - ___ = ___

Use the words in the word bank to complete the sentences below.

WORD BANK

even

odd

1. When you add two even numbers together, the total or sum will always be _____.
2. When you add two odd numbers together, the total or sum will always be _____.
3. When you add an even number together with an odd number, the total or sum will always be _____.

education.com

Copyright © 2014 Education.com LLC All Rights Reserved
More worksheets at www.education.com/worksheets

HUNTING FOR FACT FAMILIES: NUMBERS 1–15

Find all of the fact families in the puzzle below. Draw a red box around the fact family squares to show which number sentences go together.

4	6	13	=	1	+	5	=	6	5	+	1	=	6
3	10	12	2	6	-	1	=	5	6	-	5	=	1
9	2	+	4	=	6	4	+	2	=	6	2	+	4
2	6	-	2	=	4	6	-	4	=	2	3	-	13
3	12	8	+	3	=	12	8	-	9	+	6	=	15
9	8	4	3	-	8	=	1	5	6	+	9	=	15
12	1	5	-	1	=	7	14	+	15	-	9	=	6
7	4	9	7	+	3	=	7	8	15	-	6	=	9
15	6	2	+	15	=	10	16	+	1	=	15	11	-
8	12	+	3	=	15	3	+	12	=	15	2	+	3
11	15	-	12	=	3	15	-	3	=	12	6	-	2
4	+	7	=	11	3	+	11	9	-	8	=	1	7
7	+	4	=	11	4	-	6	=	2	14	+	11	9
11	-	4	=	7	7	9	=	10	1	4	-	3	1
11	-	7	=	4	11	10	+	2	=	11	7	+	10

education.com

Copyright © 2014 Education.com LLC All Rights Reserved
More worksheets at www.education.com/worksheets

HUNTING FOR FACT FAMILIES: NUMBERS 10–25

Find all of the fact families in the puzzle below. Draw a red box around the fact family squares to show which number sentences go together.

13	+	3	=	16	16	+	3	=	19	19	-	4	6
3	+	13	=	16	12	-	4	=	11	3	+	11	1
16	-	13	=	3	3	=	23	-	4	+	2	=	4
16	-	3	=	13	2	+	19	=	21	24	+	1	23
3	12	8	+	3	19	+	2	=	21	3	-	2	1
9	8	4	3	-	21	-	2	=	19	6	9	=	1
12	1	5	-	1	21	-	19	=	2	8	3	+	6
7	4	9	7	+	3	=	7	8	15	-	6	=	9
9	+	10	=	19	10	+	9	=	19	20	-	11	=
19	-	9	=	10	19	-	10	=	9	19	+	2	=
12	+	2	10	+	11	=	21	11	+	10	=	21	9
21	-	7	21	-	10	=	11	21	-	11	=	10	2
9	2	+	10	15	+	3	=	18	3	+	15	=	18
6	17	-	22	18	-	15	=	3	18	-	3	=	15
8	-	7	=	3	3	+	11	=	7	21	8	17	13

education.com

Copyright © 2014 Education.com LLC All Rights Reserved
More worksheets at www.education.com/worksheets

HUNTING FOR FACT FAMILIES: NUMBERS 25–50

Find all of the fact families in the puzzle below. Draw a red box around the fact family squares to show which number sentences go together.

35	+	20	=	26	+	16	=	42	+	20	=	52	12
8	-	4	=	16	+	26	=	42	-	10	=	22	42
21	+	12	=	42	-	26	=	16	54	+	21	=	61
98	8	+	32	42	-	16	=	26	30	-	11	=	22
29	+	15	=	44	15	+	29	=	44	1	+	35	12
44	-	29	=	15	44	-	15	=	29	4	-	12	11
9	82	5	-	1	=	7	14	+	15	-	9	=	16
10	-	42	+	8	=	50	7	39	+	10	=	49	11
25	34	8	+	42	=	50	16	10	+	39	=	49	53
36	+	50	-	42	=	8	+	49	-	39	=	10	22
65	29	50	-	8	=	42	-	49	-	10	=	39	47
14	+	56	=	79	+	20	=	67	67	-	50	49	12
56	-	14	=	68	-	26	=	1	23	28	-	10	39
15	+	9	=	36	+	11	=	47	11	+	36	=	47
19	-	18	=	47	-	36	=	11	47	-	11	=	36

education.com

Copyright © 2014 Education.com LLC All Rights Reserved
More worksheets at www.education.com/worksheets

WHERE'S THE FACT FAMILY?

Find the numbers that work together to make a fact family. Draw a red box around the number set to show that they go together.

5	8	13	2	10	4	3	11	4	2	14	8	3	11
1	4	5	11	1	19	10	10	2	1	12	1	13	6
6	13	3	6	8	2	12	8	6	9	8	7	1	8
9	10	9	2	2	1	9	5	4	9	2	12	5	2
7	4	2	3	10	7	5	4	3	5	8	11	3	1
8	2	3	9	3	8	3	11	2	7	2	8	7	15
7	9	1	8	1	2	9	4	9	10	9	18	10	5
2	1	8	5	8	9	4	7	11	5	11	8	5	6

RECORD YOUR EQUATIONS

Now, use the number sets above to write each complete fact family in the boxes below. Remember, you need two addition number sentences and two subtraction number sentences to make the fact family complete!

education.com

Copyright © 2014 Education.com LLC All Rights Reserved
More worksheets at www.education.com/worksheets

education.com

Copyright © 2014 Education.com LLC All Rights Reserved
More worksheets at www.education.com/worksheets

WHERE'S THE FACT FAMILY?

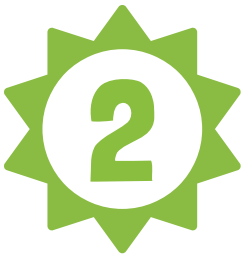

Find the numbers that work together to make a fact family. Draw a red box around the number set to show that they go together.

17	28	18	32	10	11	36	1	8	22	27	2	18	20
23	7	13	20	19	15	19	3	21	5	30	5	13	18
21	3	16	3	11	22	11	13	3	16	16	13	10	19
8	13	9	4	8	10	20	2	5	18	19	18	41	9
15	18	10	18	19	13	16	29	9	30	21	11	29	17
23	8	29	10	11	21	23	15	1	7	28	5	41	26
2	10	31	16	4	35	41	43	2	16	10	21	51	23
19	24	29	20	11	39	24	12	14	23	7	14	15	26

RECORD YOUR EQUATIONS

Now, use the number sets above to write each complete fact family in the boxes below. Remember, you need two addition number sentences and two subtraction number sentences to make the fact family complete!

education.com

Copyright © 2014 Education.com LLC All Rights Reserved
More worksheets at www.education.com/worksheets

education.com

Copyright © 2014 Education.com LLC All Rights Reserved
More worksheets at www.education.com/worksheets

WHERE'S THE FACT FAMILY?

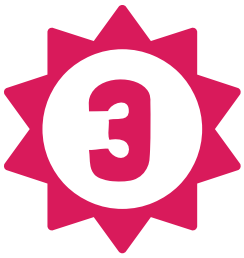

Find the numbers that work together to make a fact family. Draw a red box around the number set to show that they go together.

67	23	28	60	30	25	55	25	10	23	20	52	17	30
81	15	19	19	31	60	27	49	23	17	13	41	21	10
23	38	20	22	42	23	13	43	38	82	10	29	19	40
51	12	29	41	23	40	49	52	50	22	25	47	31	22
28	18	46	65	39	13	12	37	25	62	26	12	18	12
81	41	56	47	30	41	19	10	35	42	25	40	25	43
22	27	49	39	33	15	20	23	60	45	19	31	38	29
16	15	32	24	57	56	25	11	13	50	18	52	55	20

RECORD YOUR EQUATIONS

Now, use the number sets above to write each complete fact family in the boxes below. Remember, you need two addition number sentences and two subtraction number sentences to make the fact family complete!

education.com

Copyright © 2014 Education.com LLC All Rights Reserved
More worksheets at www.education.com/worksheets

education.com

Copyright © 2014 Education.com LLC All Rights Reserved
More worksheets at www.education.com/worksheets

Great job!

_____

is an Education.com math superstar

education.com